Version A

Statistics

Name: _____

1

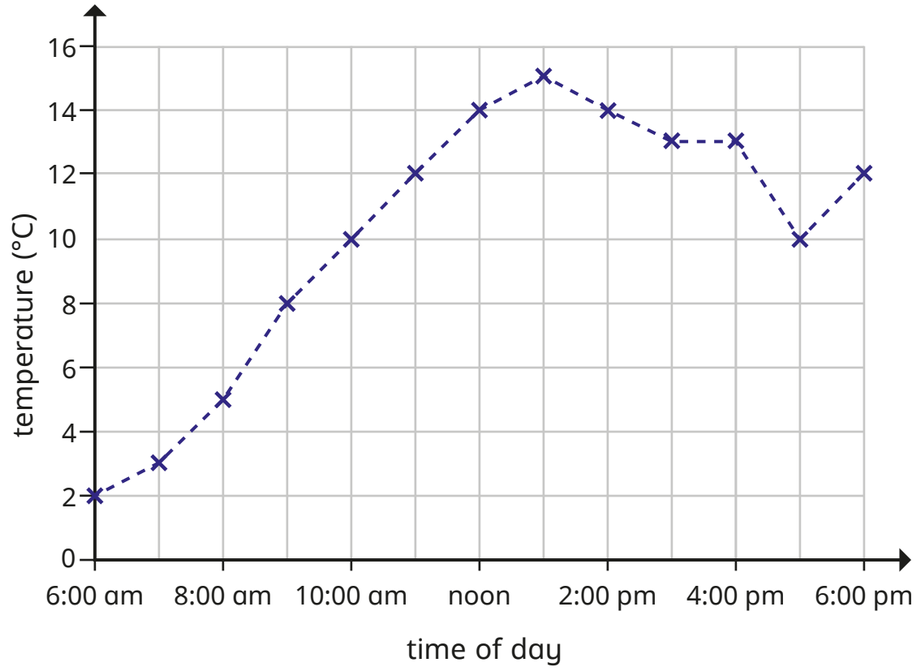

The line graph shows the average temperature in London.

At what time was the temperature the highest?

_____ 1 mark

At what times of day was the temperature 10 °C?

_____ 2 marks

What was the temperature at 4 o'clock in the afternoon?

[ ] °C 1 mark

How many degrees warmer was it at 4 pm than at 9 am?

[ ] °C 2 marks

2

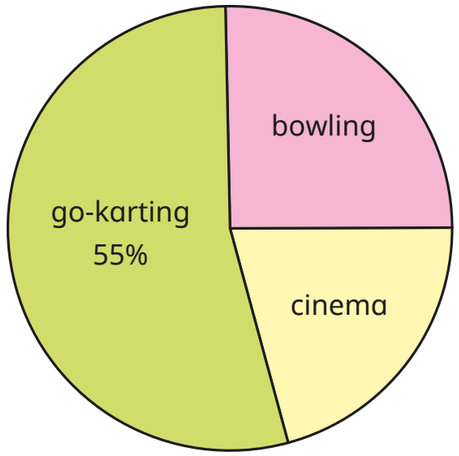

20 children were asked where they would like to go on a trip.

The results are shown in the pie chart.

What percentage of children chose bowling?

[ ] % 1 mark

What percentage of children chose the cinema?

[ ] % 2 marks

How many children chose go-karting?

[ ] 2 marks

© White Rose Maths 2024

3

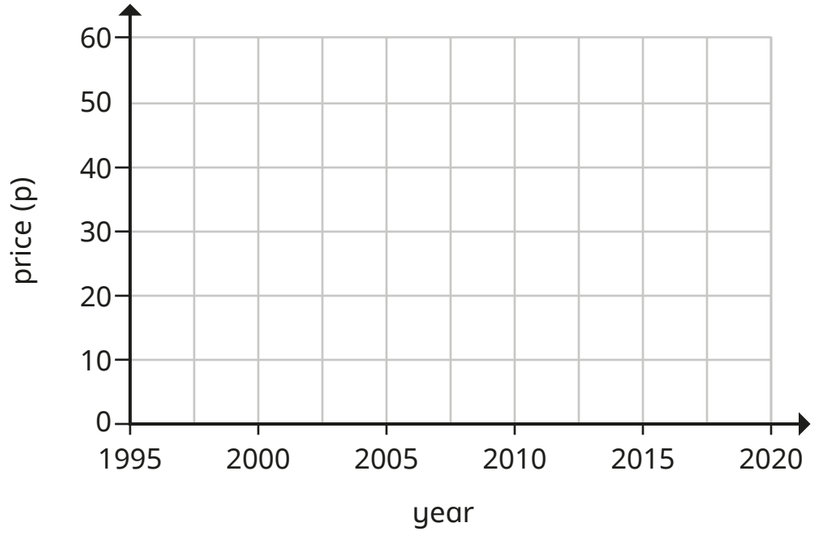

The table shows the change in the price of a chocolate bar since 1995

Year	1995	2000	2005	2010	2015	2020
Price (p)	15	20	30	30	45	60

Draw a line graph to show this information.

2 marks

4 Eva records how many glasses of water she drinks each day.

Mon	Tues	Wed	Thur	Fri	Sat	Sun
8	9	7	6	9	10	7

What is the mean number of glasses she drinks?

1 mark

The following week, the mean number of glasses is 10

How many more glasses of water did Eva drink in this week?

2 marks

5

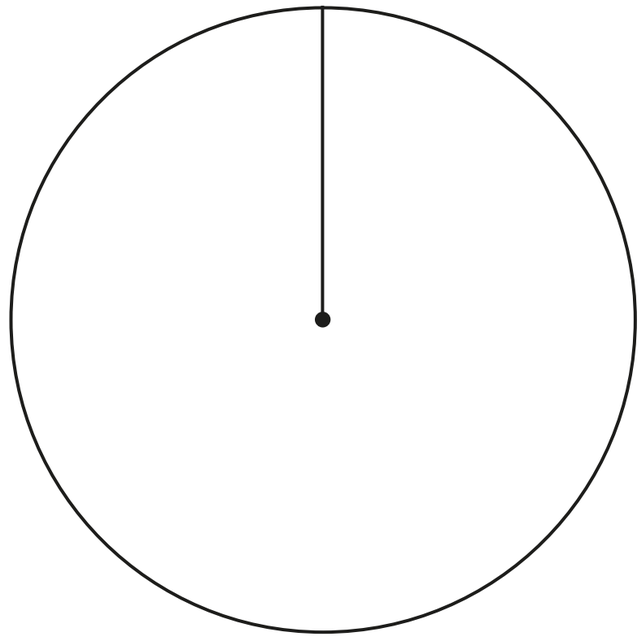

60 people were asked to choose their favourite pizza topping.

Complete the table of results.

Pizza topping	Number of people	Number of degrees
vegetable	12	72
cheese	9	
pepperoni	18	108
other	21	126
Total	**60**	

2 marks

Complete the pie chart to represent the results.

2 marks

© White Rose Education 2024